Count in 2s, 5s and 10s

1

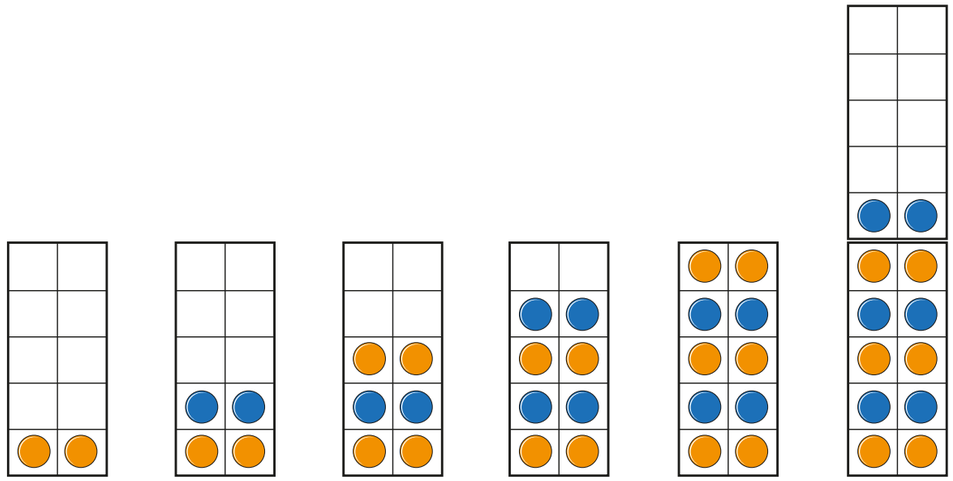

What numbers are represented?

2 Complete the number tracks.

0	2			8	10	12			

22	20					10			

3

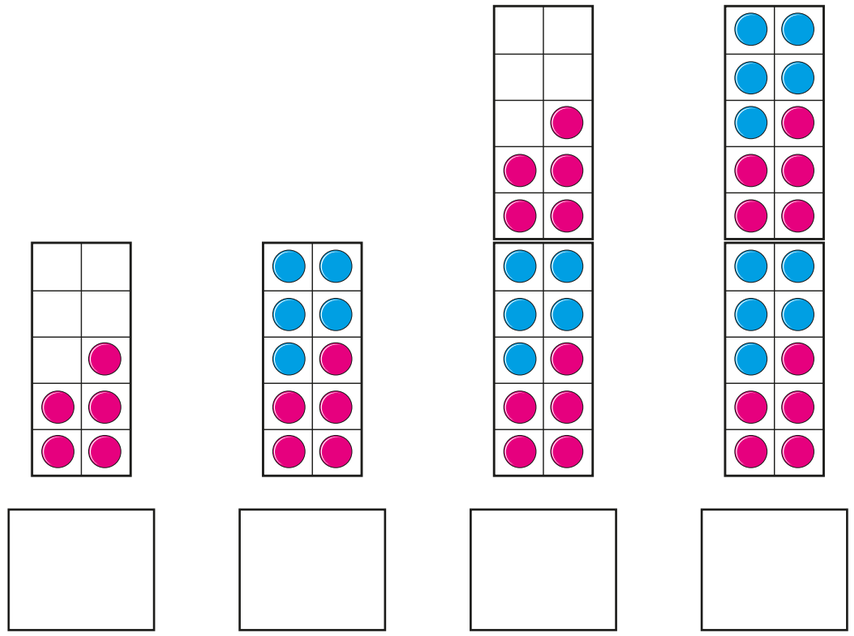

What numbers are represented?

4 Complete the number tracks.

	5	10	15						

				35	30				

© White Rose Maths 2019

5

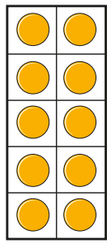

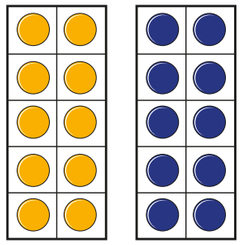

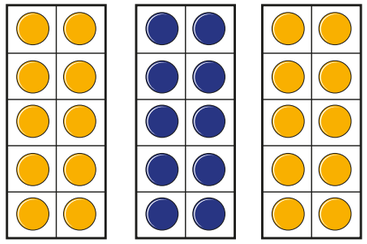

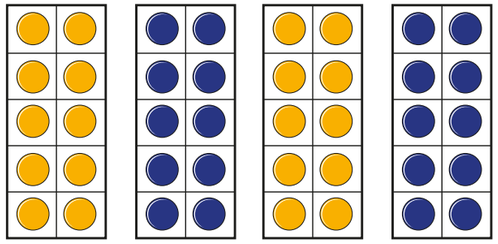

What numbers are represented?

6 Complete the number tracks.

0	10								

					40	30			

7 Circle the number that does not fit the pattern.

a) 4, 6, 8, 9, 10, 12, 14

b) 40, 30, 20, 10, 5, 0

c) 10, 20, 30, 35, 40, 50

How did you spot the odd one out?

8 Count forwards and backwards in 10s from 64

64 ☐ ☐ ☐

64 ☐ ☐ ☐

9 Is this always, sometimes or never true?

When counting in 2s, all the numbers are even.

How do you know? Talk to a partner.

© White Rose Maths 2019