Fact families – 8 facts

1 Look at the picture.

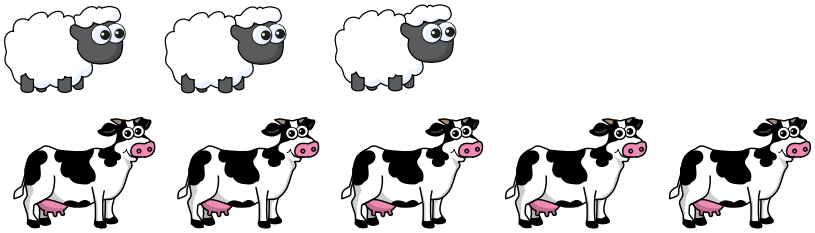

Complete the part-whole model and the fact family.

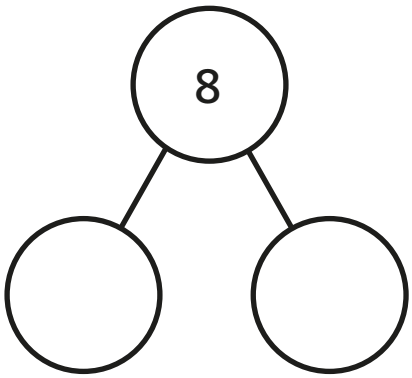

	+		=	8
	+		=	8
8	–		=	
8	–		=	

Can you write each number sentence a different way?

2 Look at the picture.

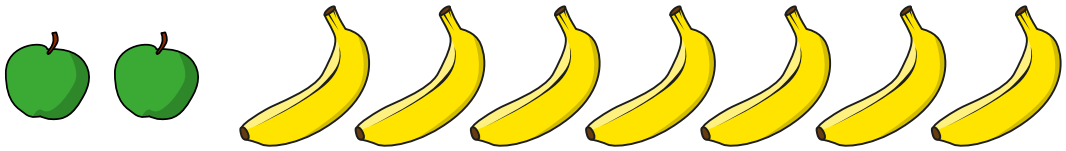

Complete the part-whole model and the fact family.

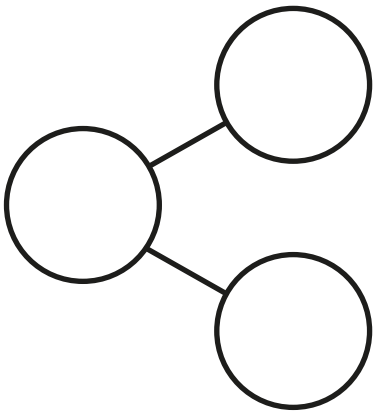

	+		=	
	+		=	
	−		=	
	−		=	

Which number sentence shows the number of apples?

Tick your answer.

Can you write each number sentence a different way?

3

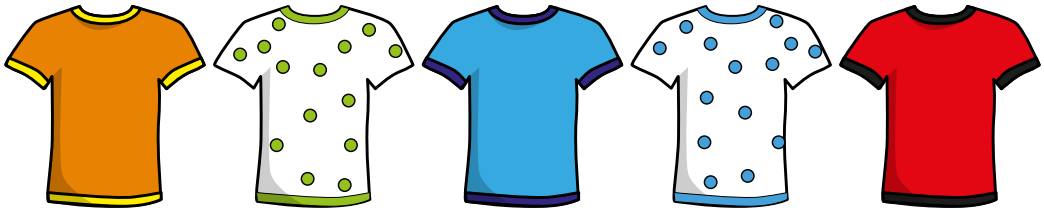

Some T-shirts have spots and some do not.

Complete the fact family.

☐	+	☐	=	☐		☐	=	☐	+	☐
☐	+	☐	=	☐		☐	=	☐	+	☐
☐	−	☐	=	☐		☐	=	☐	−	☐
☐	−	☐	=	☐		☐	=	☐	−	☐

© White Rose Maths 2019