Count objects from a group of 10

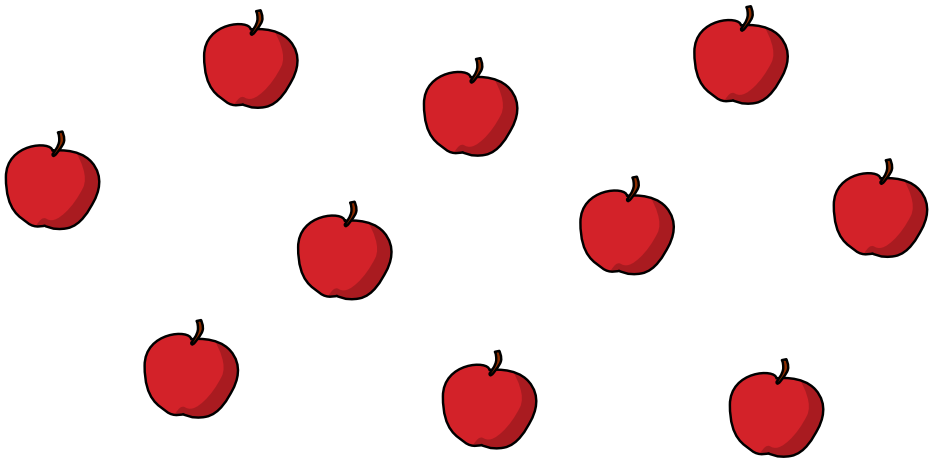

1 Here are 10 apples.

Circle 7 apples.

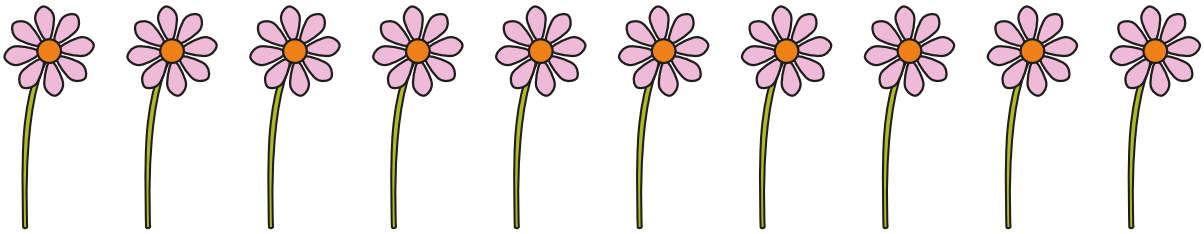

2 Here are 10 flowers.

Circle 4 flowers.

3

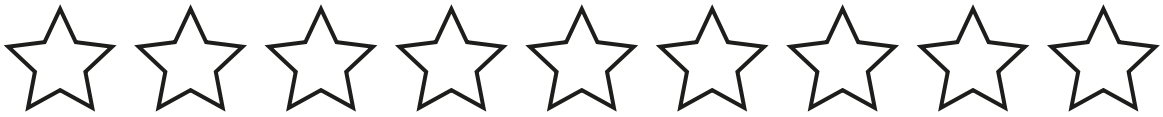

Colour 4 stars.

Compare answers with a partner.

4 Take 10 pencils or other objects.

Give 8 pencils to a partner.

How many pencils do you have left?

5

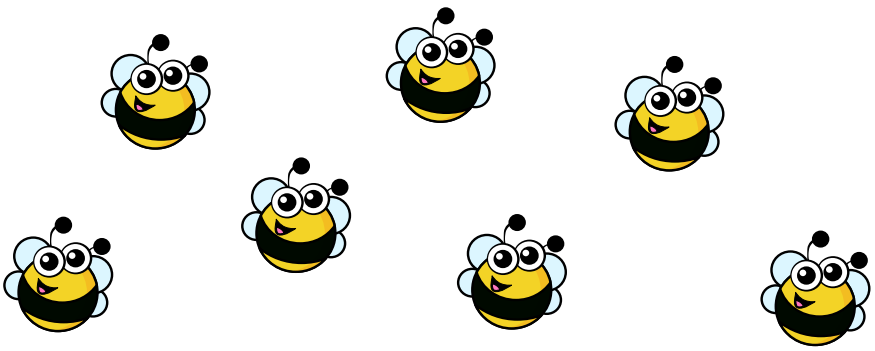

a) Circle 4 bees.

b)

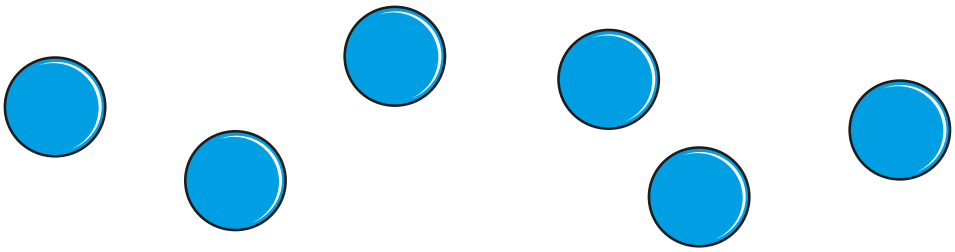

Circle 5 counters.

© White Rose Maths 2020